# TEST PAPER - Class 1
## ENGLISH

**Total Marks = 50**

A. Choose the correct option. [5 × 1 = 5]

1. Sonia is the sister of
   a. Anita ☐ b. Raman ☐ c. Vivek ☐
2. How many days makes a week?
   a. Thirty ☐ b. Nine ☐ c. Seven ☐
3. Who gave Mary a parrot?
   a. Rani ☐ b. Mummy ☐ c. Daddy ☐
4. What got stuck in the wolf's throat?
   a. spoon ☐ b. bone ☐ c. thorn ☐
5. The young mouse had a
   a. poem ☐ b. story ☐ c. plan ☐

B. Fill in the blanks with the correct word. [5 × 2 = 10]

1. The sparrows had a tiny _____.
2. Sonia has _____ cheeks
3. Friday comes before _____.
4. The little _____ was sleeping inside a seed.
5. The crane took out the _____ from the wolf's throat.

C. Tick the correct statement and cross the wrong ones. [5 × 1 = 5]

1. The sparrows have big nests. ☐
2. Raman's father is a pilot. ☐

3. There are seven days in a week. ☐

4. The raindrop told the little plant to sleep. ☐

5. The Sun said, it is better to win over people gently. ☐

D. Answer the following questions. [5 × 5 = 25]

1. Which is the last day of the week?
2. How many candles did Mary's birthday cake have?
3. What did the grocer bring to get rid of the mice?
4. Did the crane take out the bone from the wolf's throat?
5. What did the old man have around his shoulder?

E. Match the following. [5 × 1 = 5]

| | | |
|---|---|---|
| 1. | dogs | a. stable |
| 2. | sheep | b. vegetables |
| 3. | grocer | c. cake |
| 4. | horse | d. bark |
| 5. | Birthday | e. lamb |

# TEST PAPER - Class 1
## ENGLISH GRAMMAR

**Total Marks = 50**

A. Circle all the naming words in the following sentences. [5 × 1 = 5]

1. The sun is shining.
2. Lions and tigers live in the forest.
3. The boys are playing cricket.
4. Bees give us honey.
5. The clock is on the wall

B. Fill in the blanks with the correct form of the words (one to many). [5 × 2 = 10]

1. My school has many _____. (bus)
2. The _____ are jumping. (boy)
3. Many _____ had no leaves on them. (branch)
4. I put all my books in two small _____. (box)
5. Tea grows on small _____. (bush)

C. Complete these sentences with pronouns. [5 × 2 = 10]

1. Mummy made some porridge. _____ was very tasty.
2. Monkeys live on trees. _____ are clever animals.
3. My name is Ruby. _____ am six years old.
4. Meena and I are friends. _____ like to play together.
5. John is worried. _____ lost his money.

D. In each sentence, circle the describing words (adjective). [5 × 2 = 10]

1. Sunita has curly hair.
2. The grapes are sour.
3. He is an old man.
4. Sahil has a new bag.
5. A lame man came to our house.

E. Underline the doing words in the following sentences. [5 × 1 = 5]

1. The cat is chasing a mouse.
2. We eat noodles everyday.
3. The boat is sailing in the sea.
4. The birds are flying in the sky.
5. Mohit is eating a banana.

F. Fill in the blanks with 'a', 'an' or 'the'. [5 × 1 = 5]

1. There is _____ rainbow in the sky.
2. I saw _____ ostrich at the zoo.
3. _____ earth is round.
4. The hen laid _____ egg this morning.
5. _____ sun is shining bright.

G. Use 'am', 'is' or 'are' to fill in the blanks. [5 × 1 = 5]

1. It _____ very hot. I _____ thirsty.
2. These girls _____ in my class.
3. I _____ swimming in a pool.
4. My room _____ small.
5. The flowers _____ red.

# TEST PAPER - Class 1
## MATHEMATICS

**Total Marks = 50**

1. Write in figures. **[2 × ½ = 1]**
   1. Three hundred and seven ☐
   2. One hundred and fifty four ☐

2. What comes before? **[2 × ½ = 1]**
   1. ☐ 189
   2. ☐ 740

3. What comes after? **[2 × ½ = 1]**
   1. 379 ☐
   2. 280 ☐

4. What comes between? **[2 × ½ = 1]**
   1. 347 ☐ 349
   2. 259 ☐ 261

5. Put the correct sign >, <. **[2 × 1 = 2]**
   1. 437 ☐ 374
   2. 701 ☐ 710

6. Arrange in ascending order **[2 × 2 = 4]**
   1. 50 62 59 44 89
      ☐ ☐ ☐ ☐ ☐
   2. 435 170 211 101 375
      ☐ ☐ ☐ ☐ ☐

7. Arrange in descending order **[2 × 2 = 4]**
   1. 47 40 69 54 29
      ☐ ☐ ☐ ☐ ☐
   2. 179 218 109 85 270
      ☐ ☐ ☐ ☐ ☐

8. Write in expanded form **[2 × 2 = 4]**
   1. 360 ☐
   2. 238 ☐

9. Write the ordinal numbers **[2 × 2 = 4]**
   1. 7 - ☐
   2. 9 - ☐

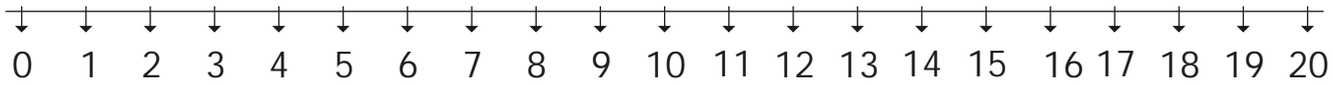


[4 × 1 = 4]

10. Use the number line given above to add or subtract the following:

1. 13 + 5 = ☐ 2. 4 + 12 = ☐ 3. 14 – 5 = ☐ 4. 9 – 6 = ☐

11. Add the following: [3 × 2 = 6]

1.
```
  2
  3
+ 3
-----
```

2.
```
  2 2
+ 3 1
  2 4
-------
```

3.
```
  5 5 3
+ 2 3 3
---------
```

12. Subtract the following: [3 × 2 = 6]

1.
```
  8 9
- 3 4
-----
```

2.
```
  5 6 8
- 2 3 6
-------
```

3.
```
  6 4
- 1 8
-----
```

13. Solve the following: [4 × 3 = 12]

1. There are 44 hens and 35 ducks in a farm. How birds are there in the farm?
2. In a basket there are 35 oranges, 11 guavas and 23 mangoes. How many fruits are there in the basket?
3. There are 379 fishes in a pond. 154 of them are blue in colour and the rest are red. How many fishes are of red colour?
4. A farmer had 46 cows in his farm. He sold 28 of them. How many cows were left in the farm?

# TEST PAPER - Class 1

## SCIENCE

**Total Marks = 50**

A. Fill in the blanks with the correct word. [10 × 2 = 20]

1. Part of a plant below the ground is called _____ system.
2. Very big plants are called _____.
3. Cow gives us _____.
4. Ship is a means of _____ transport.
5. Ocean and sea water are _____.
6. Very high hills are called _____.
7. Aeroplane is a means of _____ transport.
8. We should always cross the road at _____ crossing.
9. Post card is used to write _____.
10. We should brush our _____ twice a day.

B. Read the given statements. Put a tick ( ✓ ) or a cross ( ✗ ) in the box provided. [6 × 2 = 12]

1. Herbs are smaller than shrubs. ☐
2. Lion is the king of the forest. ☐
3. A river is bigger than an ocean. ☐
4. Telephone is a means of communication. ☐
5. We should play on the road. ☐
6. Mountains are higher than hills. ☐

C. Write one word for the following. [6 × 3 = 18]

1. Blanket of air _____
2. Biggest water body _____
3. Thick wooden stem _____
4. First medical help _____
5. Our National bird _____
6. He delivers letters _____

# TEST PAPER - Class 1

## SOCIAL STUDY

**Total Marks = 50**

A. Tick the correct option. [5 × 2 = 10]

1. The place where mother cooks food
   a. dining room ☐ b. bedroom ☐ c. kitchen ☐
2. We study in the
   a. staff room ☐ b. playground ☐ c. class room ☐
3. A washerman washes our
   a. house ☐ b. shoes ☐ c. clothes ☐
4. Who keeps our surrounding clean?
   a. policeman ☐ b. sweeper ☐ c. carpenter ☐
5. We play games in the
   a. classroom ☐ b. staff room ☐ c. playground ☐

B. Name the following people. [5 × 3 = 15]

1. A person who mends your shoes _____.
2. A person who sells fruits and vegetables _____.
3. A person who teaches you _____.
4. A person who repairs taps _____.
5. A person who stitches your clothes _____.

C. Match the following. [5 × 2 = 10]

| | |
|---|---|
| 1. Aunt | a. Father or Mother's father |
| 2. Cousin | b. Mother or Father's mother |
| 3. Grandfather | c. Father or Mother's brother |
| 4. Uncle | d. Father or mother's sister |
| 5. Grandmother | e. Uncle and Aunt's children. |

D. Write three uses of water. [3 × 5 = 15]

_____ _____ _____

# TEST PAPER - Class 1

## GENERAL KNOWLEDGE

**Total Marks = 50**

A. Name the festivals. [3 × 4 = 12]

1. It is the festival of lights _____
2. The birth of Lord Jesus is celebrated on this day _____
3. The day when there is colour all around us _____

B. Name our National Symbols. [5 × 3 = 15]

1. Our National Flower _____
2. Our National Bird _____
3. Our National Flag _____
4. Our National Tree _____
5. Our National Animal _____

C. Match the following. [5 × 1 = 5]

| | |
|---|---|
| 1. Man | (a) Kitten |
| 2. Cat | (b) New Delhi |
| 3. Snakes and Ladders | (c) Land Transport |
| 4. Capital of India | (d) Woman |
| 5. Bus | (e) Indoor Game |

D. Write the names of any three body parts. [3 × 2 = 6]

_____ _____ _____

E. Write the names of any three flowers. [3 × 2 = 6]

_____ _____ _____

F. Write the names of any three colours. [3 × 2 = 6]

_____ _____ _____

# TEST PAPER - Class 2

## ENGLISH

**Total Marks = 50**

A. Choose the correct option. [5 × 1 = 5]

1. One day a _____ attacked the shepherd boy's sheep.

   (a) lion ☐ (b) tiger ☐ (c) wolf ☐

2. Who discovered the beautiful garden?

   (a) giant ☐ (b) children ☐ (c) birds ☐

3. Trees have new leaves during

   (a) winter ☐ (b) summer ☐ (c) spring ☐

4. One day the Little Red Hen found some grains of

   (a) wheat ☐ (b) rice ☐ (c) maize ☐

5. The crocodile was

   (a) ungrateful ☐ (b) kind ☐ (c) happy ☐

B. Fill in the blanks with the correct word. [5 × 1 = 5]

1. Shiny learnt about rain water harvesting in her _____.
4. The monkey was sitting on a _____ tree.
2. The balloon always man comes on _____.
3. The Little Red Hen baked a _____.
5. The giant was not pleased to find the children in his _____.

C. Tick the correct statement and cross the wrong ones. [5 × 1 = 5]

1. The shepherd boy always told the truth. ☐
2. No one has seen the wind. ☐

3. The Little Red Hen was very hardworking. ☐

4. The crocodiles wife did not like the blue berries. ☐

5. The leaves of trees fall in winter. ☐

D. Answer the following questions. [6 × 5 = 30]

1. What did the shepherd boy look after?
2. What did Mom cook for Shiny?
3. Did the Little Red Hen's friends help in planting the grains?
4. Which games did the children play in the giant's garden?
5. What did the crocodile's wife want to eat?
6. Which season is very hot?

E. Fill in the blanks with the correct word. [3 × 1 = 3]

1. As cold as _____ (ice / fire)
2. As white as _____ (snow / coal)
3. As hard as _____ (wool / rock)

F. Make five different words with the letters of the word- [4 × ½ = 2]

HIPPOPOTAMUS

# TEST PAPER - Class 2

## ENGLISH GRAMMAR

**Total Marks = 50**

A. Underline the proper nouns and circle the common nouns. [5 × 1 = 5]

1. December is the last month of the year.
2. Taj Mahal is in Agra.
3. Sita is wearing a new dress.
4. Sunita is a clever girl.
5. Mumbai is a famous city.

B. Write the plurals of the following. [5 × 1 = 5]

1. girl _____
2. child _____
3. bus _____
4. key _____
5. man _____

C. Give the opposite gender of the following. [5 × 1 = 5]

1. mother _____
2. hen _____
3. brother _____
4. queen _____
5. grandfather _____

D. Complete the following sentences using appropriate pronouns. [5 × 2 = 10]

1. This bag belongs to Harish. _____ left it here.
2. Children played in the park. _____ enjoyed a lot.
3. Sita is a player. _____ plays badminton.
4. Karan and I will go to the library today. You can meet _____ there.
5. I love the garden. _____ is a very pretty place.

E. Underline the adjectives in the following sentences. [5 × 1 = 5]

1. Sohan is a strong boy.
2. Mr Kumar is an honest man.
3. Rani is a clever girl.
4. Mother wore a red saree.
5. My friend has curly hair.

F. Fill in the blanks with -ing form of the action words (verbs) given in the brackets. [5 × 2 = 10]

1. The girl is _____ at the man. (laugh)
2. The horse is _____ to the hill. (go)
3. The cat is _____ milk. (drink)
4. The cow is _____ grass. (graze)
5. My mother is _____ dinner. (cook)

G. Use 'am', 'is', 'are', 'was', or 'were' to fill in the blanks in the following sentences. [5 × 2 = 10]

1. Mr Singh and Mr Swami _____ talking.
2. The girls _____ going out to play.
3. Simran _____ watching TV when the doorbell rang.
4. I _____ reading a story book.
5. New Delhi _____the capital of India.

# TEST PAPER - Class 2
## MATHEMATICS

**Total Marks = 50**

1. Arrange in ascending order **(2 × 1 = 2)**
   1. 3430, 2755, 3340, 2575
   2. 1653, 2381, 1563, 2831

2. Arrange in descending order **(2 × 1 = 2)**
   1. 7298, 8279, 9287, 7897
   2. 6545, 4665, 5656, 5565

3. Put the correct sign >, <. **(2 × ½ = 1)**
   1. 2512 ☐ 2521
   2. 7600 ☐ 6700

4. What comes before? **(2 × ½ = 1)**
   1. ☐ 5277
   2. ☐ 8998

5. What comes between? **(2 × ½ = 1)**
   1. 8879 ☐ 8881
   2. 6360 ☐ 6362

6. What comes after? **(2 × ½ = 1)**
   1. 4389 ☐
   2. 7979 ☐

7. Write the short form of the following numbers. **(2 × 1 = 2)**
   1. 5000 + 700 + 80 ☐
   2. 7000 + 900 +40 + 7 ☐

8. Write in expanded form **(2 × 1 = 2)**
   1. 5497 ☐
   2. 3590 ☐

9. Write the greatest and the smallest number using the following digits **(4 × 1 = 4)**
   1. 5, 3, 7, 2
   2. 2, 3, 8, 4
   3. 8, 2, 6, 5
   4. 1, 4, 9, 6

10. Solve **(3 × 2 = 6)**

1. 3513 + 59 – 1892
2. 8329 – 2358
3. 8118 + 199 + 1550 + 187

11. Solve the following. **(2× 2 = 4)**

1.
$$\begin{array}{r} 3\ 7\ 6 \\ \times\ \ \ \ 7 \\ \hline \\ \hline \end{array}$$

2.
$$\begin{array}{r} 1\ 3\ 7\ 5 \\ \times\ \ \ \ \ \ 3 \\ \hline \\ \hline \end{array}$$

12. Divide the following. **(2 × 2 = 4)**

1. 566 ÷ 2
2. 783 ÷ 9

13. Solve the following. (5 × 4 = 20)

1. In a parking lot, there were 1539 motorcycles, 658 scooters and 877 cars. How many vehicles in all were there in the parking lot?
2. A shop had 155 kgs of onions. 13 kgs of them were rotten and thrown away. 39 kgs of them were sold. How much onion was left?
3. 6 students can sit on a bench. If there are 282 students to be seated, how many benches are needed?
4. There are 720 books in 5 shelves. How many book are there in each shelf if all shelves have equal number of books?
5. A box contains 72 apples. There are 18 boxes. How many apples are there in all?

# TEST PAPER - Class 2

## SCIENCE

**Total Marks = 50**

A. Name one thing that we get from the following animals. [5 × 1 = 5]

1. Cow _____
2. Hen _____
3. Silkworm _____
4. Bees _____
5. Sheep _____

B. Fill in the blanks. [5 × 2 = 10]

1. _____ climb with the help of tendrils.
2. The thick wooden stem of trees are called _____.
3. Our _____ help us to breathe.
4. Very high hills are called _____.
5. Our body has _____ bones.
6. The low land between two hills is called _____.

C. Tick the right and cross the wrong statement. [5 × 1 = 5]

1. The soft part of our body are the muscles. ☐
2. Living things cannot move on their own. ☐
3. Thorny plants can be seen in deserts. ☐
4. Hills are higher than mountains. ☐
5. We should wear synthetic clothes while cooking. ☐

D. Answer the following questions. [5 × 5 = 25]

1. What are man-made things?
2. Where do aquatic plants grow?
3. What are pet animals?
4. Name two natural sources of water.
5. Name three internal and three external organs of our body.

E. Match the following animals with their homes. [5 × 1 = 5]

| Animals | Homes |
|---|---|
| Ant | Coop |
| Pig | Anthill |
| Rabbit | Forest |
| Lion | Burrow |
| Hen | Sty |

# TEST PAPER - Class 2

## SOCIAL STUDY

**Total Marks = 50**

1. Tick the correct answer. [5 × 2 = 10]

(a) We get wool from

(i) Sheep ☐ (ii) Monkey ☐ (iii) Lion ☐

(b) We wear raincoats and gumboots during _____ season.

(i) Summer ☐ (ii) Winter ☐ (iii) Rainy ☐

(b) Cotton comes from

(i) Cotton plant ☐ (ii) Apple tree ☐ (iii) Rose plant ☐

(d) _____ is the festival of colours.

(i) Diwali ☐ (ii) Christmas ☐ (iii) Holi ☐

(c) Silkworm gives us

(i) Jute ☐ (ii) Silk ☐ (iii) Nylon ☐

2. Fill in the blanks. [5 × 3 = 15]

(a) All living things need _____ to grow.

(b) Food gives us _____ to work.

(c) People who eat meat, fish are called _____.

(d) _____ is festival of lights.

(e) Houses made of bricks, cement and steel are _____ houses.

3. Match the festivals with their dates [5 × 2 = 10]

| | |
|---|---|
| (a) Gandhi Jayanti | (i) 25th December |
| (b) Children's Day | (ii) 26th January |
| (c) Independence Day | (iii) 2nd October |
| (d) Republic Day | (iv) 15th August |
| (e) Christmas | (v) 14th November |

4. Name the following. [3× 3 = 9]

(a) Cotton clothes are used in _____

(b) Nylon and polyester both are _____

(d) Types of houses seen in village _____

5. Can you say where the following live? [2× 3 = 6]

(a) Fish _____ (b) Hen _____

# TEST PAPER - Class 2

## GENERAL KNOWLEDGE

**Total Marks = 50**

A. Name the following people. [5 × 3 = 15]

1. One who stitches our clothes _____
2. One who sells vegetables _____
3. One who treats us when we are sick _____
4. One who grows crops _____
5. One who makes wooden furniture _____

B. Identify the following appliances. [5 × 2 = 10]

1. It is used for keeping the room cool _____
2. It is used for drying wet hair _____
3. It is used for cooking food. It also has a whistle _____
4. It is used for washing clothes quickly _____
5. It is used for keeping food and water cold _____

C. Name our National Symbols. [5 × 2 = 10]

1. Our National Flower _____
2. Our National Bird _____
3. Our National Fruit _____
4. Our National Game _____
5. Our National Animal _____

D. Answer the following [5 × 3 = 15]

1. How many colours does the rainbow have? _____
2. What is an igloo made of? _____
3. What is the Sun - a star or a planet? _____
4. What is half of 50? _____
5. Name the shape that has three sides? _____

# TEST PAPER - Class 3

## ENGLISH

**Total Marks = 50**

A. Choose the correct option. [5 × 1 = 5]

1. Sarath never told a lie even for the sake of his own _____.

   (a) profit ☐ (b) gain ☐ (c) benefit ☐

2. Whom did the Sun send to wipe the tears of the clouds?

   (a) moon ☐ (b) stars ☐ (c) fairies ☐

3. Musa laughed at Abu Ali's

   (a) intelligence ☐ (b) cleverness ☐ (c) foolishness ☐

4. Who is charging along like troops in a battle?

   (a) fairies ☐ (b) witches ☐ (c) train ☐

5. One evening Tenali Raman was working in his

   (a) office ☐ (b) house ☐ (c) garden ☐

B. Fill in the blanks with the correct word. [5 × 2 = 10]

1. When Tenali saw some robbers hiding, he _____ inside his house.
2. While the thieves were drawing water, Tenali was _____ them.
3. The _____ helped the flock of pigeons.
4. _____ was Abu Ali's friend.
5. After running away from his master _____ reached a forest.

C. Tick the correct statement and cross the wrong ones. [5 × 1 = 5]

1. The River God was pleased with Rajan. ☐
2. King Midas was satisfied with his wealth. ☐

3. The king pigeon knew where the mouse lived. ☐

4. The Sun sent the stars to wipe the tears of the clouds. ☐

5. Androcles was killed by the lion. ☐

D. Answer the following questions. [6 × 5 = 30]

1. Who was Sarath? What quality did he possess?
2. What did the god grant Midas?
3. Where did the clouds go on a summer's day?
4. What did the flock of pigeons find under the banyan tree?
5. Where did Abu Ali go to buy donkeys?
6. Why did Tenali Raman speak loudly to his wife?

# TEST PAPER - Class 3
## ENGLISH GRAMMAR

**Total Marks = 50**

A. Write whether the following are statements, questions or exclamatory sentences. [5 × 2 = 10]

1. Do you like chocolate cake? _____
2. The sun rises in the east. _____
3. Wow! What a wonderful story. _____
4. Is your brother older than you? _____
5. May God save him! _____

B. Match the subject and predicate and write them in the space given below. [5 × 1 = 5]

| | |
|---|---|
| 1. This train | (a) grows wheat. |
| 2. The bats | (b) is called the ship of the desert. |
| 3. The earth | (c) can see at night. |
| 4. The camel | (d) is going to Chennai. |
| 5. The farmer | (e) is round in shape. |

C. Some words have been underlined in the sentences below. Write down what kind of nouns they are. [5 × 2 = 10]

1. My <u>mother</u> is a doctor. _____
2. I have an <u>album</u> of stamps. _____
3. We live in <u>India.</u> _____
4. We should always speak the <u>truth</u>. _____
5. <u>Simi</u> is a clever girl. _____

D. Fill in the blanks with suitable pronouns. [5 × 1 = 5]

1. The puppy now feeds _____.
2. The chairs are _____. We bought them yesterday.
3. The boys went to school, but _____ were late.
4. Sam and I are very tired. _____ are going to bed.
5. Aarti is my sister. _____ is nine years old.

E. Select the adjectives in the following and say to which kind each belong. [5 × 2 = 10]

1. Rahul is a lazy boy. _____
2. He has much money. _____
3. Three boys ran down the street. _____
4. Look at that monkey. _____
5. This necklace is not mine. _____

F. Fill in the blanks with the correct form of adjectives given in the brackets. [5 × 2 = 10]

1. Glass bottles are _____ than plastic bottles. (good)
2. Cotton is _____ than wood. (light)
3. He is the _____ man in town. (rich)
4. Of all the activities, climbing the rope was the _____. (tough)
5. Bicycles are _____ than cars. (slow)

# TEST PAPER - Class 3

## MATHEMATICS

**Total Marks = 50**

A. Write the greatest and smallest 5-digit numbers using the following digits. [2 × 2 = 4]

| | Digits | Greatest Number | Smallest Number |
|---|---|---|---|
| 1. | 2, 5, 1, 7, 6 | | |
| 2. | 1, 4, 9, 2, 8 | | |

B. Write the place value and face value of the underlined digits. [2 × 2 = 4]

| | Digits | Place Value | Face Value |
|---|---|---|---|
| 1. | <u>3</u>5,269 | | |
| 2. | 29,<u>4</u>78 | | |

C. Solve the following. [2 × 2 = 4]

1.
```
  T.TH TH  H  T  O
   2  5  6  4  3
+  3  8  4  5  7
_____________
_____________
```

2.
```
  T.TH TH  H  T  O
   9  3  5  7  2
-  1  7  8  3  5
_____________
_____________
```

D. Find the product of: [2 × 2 = 4]

1.
```
   3 7 6 5
×    2 7
_________
_________
```

2.
```
   6 7 5
× 2 4 3
_________
_________
```

E. Find the quotient and remainder [3 × 2 = 6]

1. 33898 ÷ 7 2. 5459 ÷ 13 3. 2693 ÷ 12

F. Write two equivalent fractions. [2 × 2 = 4]

1. $\frac{1}{4}$ 2. $\frac{3}{5}$

G. Find out the value of [2 × 2 = 4]

1. $\frac{1}{3}$ of 36 2. $\frac{1}{5}$ of 80

H. Solve the following [5 × 4 = 20]

1. *A milk vendor sells 367 litres of milk on the first day and 489 litres of milk on the second day. What is the total quantity of milk sold by him?*
2. *480 oranges were distributed among 15 children. How many oranges did each child get?*
3. *In a village there are 7693 children and 8278 adults. What is the total population of the village?*
4. *There are 29 busses in a school. If 48 students travel in each bus, how many come to school by bus?*
5. *In a library, 18 books are kept on a shelf. If there are 269 shelves, how many books can be kept in the library altogether.*

# TEST PAPER - Class 3

## SCIENCE

**Total Marks = 50**

A. Tick ( ✓ ) the right statement and cross ( ✗ ) the wrong ones. [5 × 1 = 5]

1. Fishes can breathe under water. ☐
2. The fruits that can be eaten are called inedible fruits. ☐
3. Animals like rabbit, squirrel and rats are called gnawers. ☐
4. Chameleon can change its colour according to its surrounding. ☐
5. Our sense organs are also part of our nervous system. ☐

B. Match the columns. [5 × 1 = 5]

| Column A | Column B |
|---|---|
| 1. Leaves | a. aquatic animal |
| 2. Fruits that cannot be eaten | b. short and soft |
| 3. Fish | c. lungs |
| 4. Down Feathers | d. inedible fruits |
| 5. Respiratory system | e. Stomata |

C. Fill in the blanks. [5 × 1 = 5]

1. Every thing that surrounds us is known as our _____.
2. The process of a new plant growing from a seed is called _____ .
3. Frogs catch insects with their _____.
4. Birds have _____ bones.
5. Amphibians can breathe in _____ as well as on _____.

D. Answer the following questions. [6 × 5 = 30]

1. How do the following breathe?
   (a) Human beings (b) Fish
2. What is photosynthesis?
3. Why do animals need food?
4. What are mammals?
5. Name the five sense organs of the human body.
6. Why do birds make nest?

E. Give two examples for each of the following. [5 × 1 = 5]

1. Animals that live in water _____ _____
2. Aquatic bird _____ _____
3. Animals that fly in air _____ _____
4. Birds that do not fly at all _____ _____
5. Animals that live on trees _____ _____

# TEST PAPER - Class 3

## SOCIAL STUDY

**Total Marks = 50**

A. Tick the correct option. [5 × 1 = 5]

1. The layer of air surrounding the Earth is called

   (a) Hemisphere (b) Atmosphere (c) Lithosphere

2. The world's largest ocean is

   (a) Pacific (b) Indian (c) Atlantic

3. The closest neighbour of Earth is the

   (a) Sun (b) Pole Star (c) Moon

4. Bursting of firecrackers pollutes the

   (a) air (b) water (c) soil

5. The headquarters of the Central Government is in

   (a) Delhi (b) Mumbai (c) Chennai

B. Fill in the blanks. [5 × 1 = 5]

1. There are _____ planets in the Solar System.
2. The air becomes _____ away from the Earth's surface.
3. The President of India lives in the _____.
4. _____ is the capital of Karnataka
5. _____ is the main festival celebrated in Kolkata.

C. Write 'T' for true or 'F' for false statements. [5 × 1 = 5]

1. There are seven continents and four oceans.
2. The Sun is the nearest star to the Earth.
3. Prime Minister is the Head of the Central Government.
4. Ranchi is the capital of Bihar.
5. New Delhi was planned by Sir Edwin Lutyens.

D. Match the following. [5 × 1 = 5]

| | |
|---|---|
| 1. Earth | (a) Cricket stadium |
| 2. Lakshadweep | (b) Railway station |
| 3. Lok Sabha and Rajya Sabha | (c) Kavaratti |
| 4. Eden Garden | (d) Home for all living things |
| 5. Sealdah | (e) Houses of Parliament |

E. Answer the following questions. [6 × 5 = 30]

1. What is the difference between horizon and coast?
2. What is a compass used for?
3. Why is no life possible on the moon?
4. Write a few ways to control air pollution?
5. Why has India been divided into many states?
6. What is the name of Delhi's international airport?

# TEST PAPER - Class 3

## GENERAL KNOWLEDGE

**Total Marks = 50**

A. Answer the following. [25 × 2 = 50]

1. What word is used to denote a group of lions? _____
2. Which is the largest organ in the human body? _____
3. What does a doctor use to listen to your heart and lungs? _____
4. What does a florist sell? _____
5. Which state is famous for the Padayani folk dance? _____
6. Complete the simile- 'As busy as a _____' _____
7. What did the Wright brothers invent? _____
8. Which bird can fly backwards? _____
9. Which city is also known as 'Pink Citys'? _____
10. Name the capital of China _____
11. Cricket bats are made from the woods of this tree _____
12. What is the national sport of Brazil? _____
13. Sugar is made from this plant _____
14. Number of ribs in a human body _____
15. What mode of transportation can take you to the moon? _____
16. Name the vehicle on which Eskimos travel. _____
17. Which disease do mosquitoes spread? _____
18. A mammal that can fly _____
19. This animal carries its baby in a pouch. _____
20. Which country's national sport is Hockey? _____
21. In what part of an aircraft does a pilot sit? _____
22. The largest animal of the world _____
23. Which book contains different types of maps? _____
24. First Indian to go into space _____
25. The largest organ in our body _____

# TEST PAPER - Class 4

## ENGLISH

**Total Marks = 50**

A. Choose the correct option. [6 × 2 = 12]

1. Who was singing in the summer season

   (a) an ant ☐ (b) a bee ☐ (c) a grasshopper ☐

2. What did the boy, now a man, take from the tree to make a boat?

   (a) leaves ☐ (b) branches ☐ (c) trunk ☐

3. How many kisses does the poet give to her mother?

   (a) five ☐ (b) ten ☐ (c) fifteen ☐

4. The princess did not have any interest in

   (a) food ☐ (b) studies ☐ (c) gardening ☐

5. Julie, Raghav and Murthy are

   (a) friends ☐ (b) neighbour ☐ (c) siblings ☐

6. It was difficult for him even to arrange for _____ square meals a day.

   (a) two ☐ (b) four ☐ (c) three ☐

B. Fill in the blanks with the correct word. [5 × 1 = 5]

1. The ant was dragging a large ear of _____.
2. The King had a beautiful princess named _____.
3. In the poem 'The Letter' the poet is writing a letter to her _____
4. When the clock struck _____ the shoemaker and his wife saw two tiny men come in.
5. Weaver birds stick a _____ in their nest for light.

C. Tick the correct statement and cross the wrong ones. [5 × 1 = 5]

1. The grasshopper did not store for itself during summer. ☐
2. Abou got frightened of the angel. ☐

3. The shoemaker was a wealthy man. ☐

4. Abou asked the angel to write his name in another list. ☐

5. The shoemaker and his family never remembered the elves. ☐

D. Answer the following questions. [7 × 4 = 28]

1. What happened to the grasshopper during winter?
2. Why were the King and the Queen always worried?
3. What does an ornithologist study?
4. In the poem ' The Letter' what does the poet do after the envelope is ready?
5. What did Abou see in his room one night?
6. Why did the little boy visit the tree everyday?
7. What did the shoemaker and his wife decide to do one night?

# TEST PAPER - Class 4
## ENGLISH GRAMMAR

**Total Marks = 50**

A. Circle the collective nouns in the following sentences. [5 × 1 = 5]

1. Our team played very well.
2. A crowd is gathering outside.
3. The teacher punished the whole class.
4. A bouquet of flowers was given to the Chief Guest.
5. A flight of steps led to the top of the tower.

B. Rewrite the following sentences changing the gender of underlined words. Make other changes if required. [5 × 2 = 10]

1. My <u>aunt</u> visits her <u>niece</u> every Sunday.
2. A <u>wizard</u> put the <u>prince</u> to sleep.
3. The <u>headmaster</u> gave away the prizes to the <u>boys</u>.
4. The <u>authoress</u> is writing a book about the <u>empress</u>.
5. The <u>waiter</u> brought the birthday cake with ten candles on it.

C. The pronouns are underlined in the following sentences. Write what type they are. [5 × 1 = 5]

1. She sent <u>me</u> a letter. _____
2. This book is <u>mine</u>. _____
3. <u>They</u> are playing hockey. _____
4. She locked <u>herself</u> in the room. _____
5. <u>What</u> do you want for your birthday? _____

D. Underline the adjectives in the following sentences and write what kind they are in the space provided beside each sentence. [5 × 2 = 10]

1. We have five fingers in one hand. _____
2. This book belongs to Amit. _____
3. Which bag is yours? _____
4. Mrs Jyoti is our class teacher. _____
5. January is the first month of the year. _____

E. Complete the table. [5 × 2 = 10]

| Positive | Comparative | Superlative |
|---|---|---|
| 1. sweet | _____ | _____ |
| 2. bad | _____ | _____ |
| 3. heavy | _____ | _____ |
| 4. thin | _____ | _____ |
| 5. beautiful | _____ | _____ |

F. Pick out the verbs in the following sentences. Put the transitive verbs in one column and the intransitive verbs in another. [5 × 2 = 10]

| | Transitive | Intransitive |
|---|---|---|
| 1. He opened the door. | _____ | _____ |
| 2. The rain started | _____ | _____ |
| 3. She gave a cookie to the child. | _____ | _____ |
| 4. He rang the doorbell. | _____ | _____ |
| 5. The earth moves. | _____ | _____ |

# TEST PAPER - Class 4

## MATHEMATICS

**Total Marks = 50**

A. Put commas according to the Indian system and International system of numeration. [2 × ½ = 1]

1. 7865649 2. 2793401

B. Write in expanded form. [2 × 1 = 2]

1. 395764 2. 184352

C. Round of the numbers to the nearest hundreds. [2 × 1 = 2]

1. 909 2. 891

D. Find the sum of: [2 × 1 = 2]

1. 893569 + 493 2. 253649 + 214769

E. Subtract: [2 × 2 = 4]

1. 955753 – 799988 2. 893961 – 295878

F. Find the product of: [2 × 2 = 4]

1. 489 × 29 2. 3699 × 87

G. Divide: [2 × 2 = 4]

1. 12523 ÷ 7 2. 10701 ÷ 9

H. Solve the following. [5 × 3 = 15]

1. The cost of 7 kg of rice is ` 560. Find the cost of 4 kg of rice.
2. 9 litres of Badam milk costs ` 630. Find the cost of 5 litres of milk.
3. The cost of a competitive exam book is ` 875. Find the cost of 5 books.

4. The cost of 5 dozens of banana is ` 125. Find the cost of 7 dozens.

5. The cost of 8 shirts of the same kind is ` 2800. Find the cost of 5 shirts.

I. Find the HCF by Prime Factor Method. [2 × 2 = 4]

1. 20, 25 2. 15, 25, 40

J. Find the LCM. [2 × 2 = 4]

1. 15, 20 2. 10, 12, 18

K. Find the sum. [2 × 2 = 4]

1. $\frac{2}{3} + \frac{3}{4}$ 2. $\frac{1}{12} + \frac{5}{12} + \frac{3}{12}$

L Subtract. [2 × 2 = 4]

1. $\frac{5}{7} - \frac{2}{7}$ 2. $8\frac{3}{4} - 1\frac{1}{4}$

# TEST PAPER - Class 4

## SCIENCE

**Total Marks = 50**

A. Give one example for each of the following. [9 × 1 = 9]

1. Plants that grow in plains _____
2. Plants that grow in hilly areas _____
3. Plants that grow in coastal areas _____
4. Kind of teeth _____
5. Insectivorous plant _____
6. Saprophytes _____
7. Source of Proteins _____
8. Source of Fats _____
9. Source of Minerals _____

B. Match the following. [6 × 1 = 6]

| | |
|---|---|
| 1. premolar | (a) eyetooth |
| 2. molars | (b) mammals |
| 3. incisors | (c) cracking teeth |
| 4. canines | (d) tooth decay |
| 5. dolphins | (e) grinding teeth |
| 6. plaque | (f) cutting teeth |

C. Answer the following questions. [7 × 3 = 21]

1. What are aquatic plants? What are their different types?
2. Why do trees on mountains have needle-shaped leaves?
3. Name two animals that
   (a) Give birth directly (b) lay eggs.
4. What is humidity. Why do we feel uncomfortable during a hot humid day?
5. What is the difference between Milk Teeth and Permanent Teeth?
6. What are the main parts of the tooth?
7. How are fats useful to us?

D. Tick the correct statements and cross the wrong ones. [5 × 1 = 5]

1. The pupa is the resting stage in the life cycle of a butterfly.
2. Coconut and Palms grow very well in coastal areas.
3. Fir is a cone shaped tree that grows well in the mountains.
4. We should exercise immediately after eating.
5. French Fries and Potato chips are rich in fat.

E. Fill in the blanks. [9 × 1 = 9]

1. Mangroves can grow in swampy areas because it develops _____ roots.
2. The _____ of cactus usually becomes green and carries out Photosynthesis.
3. The _____ of the egg has the baby inside it.
4. The simplest way to purify water is by _____.
5. Rohan is a month old baby, the number of teeth which you expect to see inside his mouth is _____.
6. Starch is changed into _____ by saliva.
7. A tooth has 3 main parts, they are the _____, the _____ and the _____.
8. Growing children need more of _____ in their food stuff.
9. Vitamins and Minerals are also known as _____ foods.

# TEST PAPER - Class 4

## SOCIAL STUDY

**Total Marks = 50**

A. Tick the correct option. [6 × 1 = 6]

1. The Yamuna joins the Ganga near Allahabad. This place is called the
   (a) Sangam ☐ (b) Kosi ☐ (c) Padma ☐
2. The longest river in the Deccan Plateau is
   (a) Godavari ☐ (b) Ganga ☐ (c) Yamuna ☐
3. The Andaman and Nicobar Island are known as
   (a) Coral island ☐ (b) Emerald island ☐ (c) Plains ☐
4. A fertile place in a desert is called a/an
   (a) Sand dune ☐ (b) Oasis ☐ (c) Delta ☐
5. When your friend tells you that it is a cold and wet day, he is telling about the
   (a) Climate ☐ (b) Weather ☐ (c) Season ☐
6. Mountain soil is very rich in
   (a) humus ☐ (b) fertilizers ☐ (c) iron ore ☐

B. Fill in the blanks. [8 × 1 = 8]

1. The highest mountain peak is _____ in Nepal.
2. The Himachal range is located between _____ and _____.
3 The Brahmaputra originates in Tibet, where it is called the_____.
4. Deccan Plateau is also called the Great _____ Plateau.
5. Kavaratti is the capital of _____.
6. People travel on camels across the desert in groups called _____.
7. The physical feature of a region influence its _____.
8. Soil is an important _____ resource.

C. Write 'T' for true or 'F' for false statements. [6 × 1 = 6]

1. The river Ganga starts from the glacier Gangotri. ☐
2. The soil that rivers bring with them, make the Northern Plains very fertile. ☐

3. The Red soil is very fertile and is suitable for growing cotton. ☐
4. Chennai is the most important seaport of the Coromandel coast. ☐
5. Rajasthan receives less rainfall than Meghalaya. ☐
6. Laterite soil has been formed from lava rocks. ☐

D. Match the following. [6 × 1 = 6]

| | | | |
|---|---|---|---|
| 1. | Lowest range in the Himalaya | (a) | Satluj |
| 2. | Kavaratti | (b) | Small hills of sand |
| 3. | Bhakra Nangal Dam | (c) | humus |
| 4. | Red soil | (d) | Shiwalik |
| 5. | Small hills of sand | (e) | Capital of Lakshdweep |
| 6. | Mountain soil | (f) | oxides of iron |

E. Answer the following questions [8 × 3 = 24]

1. Mention three ways in which the Himalayas are important to our country.
2. Which is the most fertile soil for farming?
3. Name the hill ranges that surround the Southern Plateaus.
4. Explain the importance of the coastal plains with at least three points.
5. Name the six types of soil found in India.
6. What is the difference between weather and climate?
7. What is an oasis?
8. Why is the camel called the 'ship of the desert'?

# TEST PAPER - Class 4

## GENERAL KNOWLEDGE

**Total Marks = 50**

A. Give the collective term for the following groups. [6 × 2 = 12]

1. Lions _____
2. Judges _____
3. Owls _____
4. Monkeys _____
5. Crows _____
6. Whales _____

B. Name the following [9 × 2 = 18]

1. An instrument used to measure the difference in sound _____
2. An instrument used for measuring rainfall _____
3. An instrument used for measuring tmospheric pressure _____
4. A portable computer that has a flat screen _____
5. An instrument used for checking the purity of milk _____
6. An instrument used for measuring earthquakes _____
7. A letter sent through the internet _____
8. An instrument used to measure blood pressure _____
9. An instrument used for viewing distant objects. _____

C. Name the rivers on whose banks the following cities are situated. [5 × 2 = 10]

1. Agra _____
2. Srinagar _____
3. Lucknow _____
4. Kolkata _____
5. Cuttack _____

E. Give the new names of the following [5 × 2 = 10]

1. Persia _____
2. Formosa _____
3. Malaya _____
4. Congo _____
5. Constantinople _____

# TEST PAPER - Class 5

## ENGLISH

**Total Marks = 50**

A. Choose the correct option. [7 × 1 = 7]

1. The pied piper had freed other towns of

   (a) dogs and cats ☐ (b) beetles and bats ☐ (c) mice and rats ☐

2. Who encouraged the little kite to fly?

   (a) The red kite ☐ (b) the big kite ☐ (c) the boys ☐

3. Who was sent to bring the spirit level?

   (a) Mr Goggles ☐ (b) Tom ☐ (c) Tim ☐

4. Dame Van Winkle had _____ while Rip was away.

   (a) slept ☐ (b) died ☐ (c) waited ☐

5. In the poem 'Day by Day I float My Paper Boats' the poet floats his paper boats in a

   (a) pond ☐ (b) stream ☐ (c) river ☐

6. In trying to discourage Florence her parents sent her to _____.

   (a) France ☐ (b) Germany ☐ (c) Italy ☐

7. Akbar was discussing about the nature of _____.

   (a) animals ☐ (b) plants ☐ (c) human beings ☐

B. Fill in the blanks with the correct word. [5 × 2 = 10]

1. One should face the challenges in life by being _____.
2. Florence went to _____ to train as a nurse.
3. The only thing Rip Van Winkle disliked was _____.
4. The pied piper played a _____.
5. Uncle Podger was able to hang the picture around _____.

C. Tick the correct statement and cross the wrong ones. [6 × 1 = 6]

1. The Pied Piper did not live in Hamelin.
2. All the courtiers requested the Emperor to pay the reward to the poor man.

3. Rip was a cruel and rude person. ☐
4. Florence Nightingale wrote about the need for reforms in the army. ☐
5. Birbal was very intelligent and possessed a sharp presence of mind. ☐
6. Uncle Podger cut himself with the glass. ☐

D. Answer the following questions. [9 × 3 = 27]

1. How many gold coins did the Pied Piper ask, to get rid of the rats?
2. What did Florence Nightingale decide to do when she was seventeen years old?
3. What did the little kite think would happen if it ever tried to fly?
4. Why did the Emperor refuse to reward the poor washerman?
5. What did Uncle Podger offer to do?
6. In the poem 'If I Knew' what does the poet want to put in the box?
7. What did Rip usually do when his wife scolded him?
8. Who has composed the poem 'Day by Day I Float my Paper Boats'?
9. What was Rip's first thought on waking up?

# TEST PAPER - Class 5
## ENGLISH GRAMMAR

**Total Marks = 50**

A. Write whether the sentence is declarative, imperative, interrogative or exclamatory. [5 × 1 = 5]

1. Watch out for the squirrel!
2. Has the train left?
3. Alas! He is dead.
4. The sun rises in the east.
5. Paint the door now.

B. Fill the blanks with Articles 'a', 'an' or 'the' where necessary. [6 × 1 ½ = 9]

1. _____ Himalayas are _____ highest mountains in _____ world.
2. _____ grasspopper is _____ insect.
3. Brian is _____ European, but his wife Seema is _____ Indian.
4. My sister is in _____ classroom.
5. Tina has got _____ cat. What is _____ cat's name?
6. Do you remember _____ girl that we saw last night?

C. State whether the underlined words are Possessive Pronouns (PP) or Possessive Adjectives (PA). [5 × 1 = 5]

1. I went to the park with some friends of <u>mine</u>.
2. We know <u>their</u> names, but they don't know <u>ours</u>.
3. Let me take <u>my</u> books. I do not want to borrow any of <u>his</u>.
4. She had finished <u>her</u> work, and so helped me to finish <u>mine</u>.
5. Sam says that this is <u>his</u> book, but I think it is <u>mine</u>.

D. **Fill in the blanks with the correct tense of the verbs in brackets.** [7 × 1 = 7]

1. Yesterday at nine he _____ in front of his computer. (sit)

2. So far, she _____ five stories for children. (write)
3. A bird sat on the window that I _____ only a minute before. (clean)
4. He _____ since Monday. (sick)
5. Rosy is very tired because she _____ for 18 hours. (not sleep)
6. We _____ to the circus last week. (go)
7. I_____ my work already. I'm ready to go for a walk with you. (finish)

E. Change the voice of the following. [6 × 2 = 12]

1. Do not laugh at the poor.
2. Somebody stole my pen.
3. The old man did all the work.
4. Are you telling the truth?
5. By whom was the door opened?
6. The teacher was pleased with her work.

F. Underline the adverbs in the given sentences and write their kinds. [6 × 2 = 12]

1. My uncle will come today.
2. Why is Rita so happy?
3. We always go for an evening walk.
4. The letter is well written.
5. This novel is very interesting.
6. The children are waiting outside.

# TEST PAPER - Class 5
## MATHEMATICS

**Total Marks = 50**

I. Write the number names according to Indian and International system: [3 × 2 = 6]

*(a) 75793468*

*(b) 23842197*

*(c) 59872631*

II. Convert into mixed fractions : [4 × 2 = 8]

*(a)* $\frac{88}{7}$ *(b)* $\frac{89}{6}$ *(c)* $\frac{68}{3}$ *(d)* $\frac{75}{4}$

III. Solve the following. [3 × 2 = 6]

*(a)* $\frac{5}{2} \times 2\frac{3}{4} \times \frac{8}{11}$ *(b)* $2\frac{10}{21} \times 28$ *(c)* $4\frac{4}{15} \times 3\frac{1}{8} \times 2\frac{2}{5}$

IV. Find the LCM [2 × 2 = 4]

*(a) 28, 42 and 80*

*(b) 80, 120 and 40*

V. Find the HCF [2 × 2 = 4]

*(a) 54, 72 and 96*

*(b) 48, 56 and 106*

VI. Solve the following. [7 × 2 = 14]

(a) 88.88 – 8.18 + 5.16

(b) 1.7 X 4.18 = _____

(c) 12.37 X 3.4

(d) 53.78 X 0.4

(e) $\frac{762.85}{1000}$

(f) 1.2 X 2.1 X 3.3

(g) 2.76 ÷ 1.2

VII. Solve the following. [4 × 2 = 8]

1. Shiva buys $4\frac{1}{2}$ litres of milk in the morning and $7\frac{1}{2}$ litres of milk in the evening. Find the total quantity of milk he bought.
2. The cost of 1 Kg. of rice is` 38.00. Find the cost of $8\frac{1}{2}$ Kg. of rice.
3. A bag of apple weighs $3\frac{1}{4}$ Kg. If $152\frac{3}{4}$ Kg. of apples are to be packed in bags, how many bags will be required?
4. Find the sum of 72.15; 233.10; 145.010; 265.217 and subtract it from 951.009.

# TEST PAPER - Class 5

## SCIENCE

**Total Marks = 50**

A. Choose the correct option. [5 × 1 = 5]

1. A baby plant inside a seed gets its food from -

   (a) Cotyledons (b) Seed coat (c) Roots

4. A grasshopper breathes through its

   (a) spiracles (b) gills (c) skin

3. Hinge joint is present in the

   (a) shoulder (b) neck (c) knee

4. The fire caused by electricity can be put off by throwing

   (a) water (b) sand (c) blanket

5. Which of the following is a non-communicable disease?

   (a) Measles (b) Malaria (c) Goitre

B. Give one example for each of the following. [5 × 1 = 5]

1. Seeds dispersed by wind _____
2. Plants that can grow from spores _____
3. Migratory bird _____
4. Communicable Diseaset _____
5. Sense organ _____

C. Answer the following questions. [6 × 5 = 30]

1. What are agents of dispersal?
2. What is the role of spiracles in insects?
3. What is the difference between voluntary and involuntary muscles?
4. Name the organs that form the nervous system.

5. What is first aid? How does it help the victim?
6. What is a disease? Name any three diseases.

[5 × 1 = 5]

D. Write one word for the following.

1. The substance inside long bones _____
2. The largest part of the brain _____
3. The tough tissues which join muscles to bone _____
4. Coloured part of the eye _____
5. Immediate help given to injured people _____

[5 × 1 = 5]

E. Fill in the blanks.

1. Front legs are also called _____.
2. Animals which gnaw their food are called _____.
3. A broken bone is called a _____.
4. Malaria is caused by _____.
5. Involuntary muscles are also called _____.

# TEST PAPER - Class 5

## SOCIAL STUDY

**Total Marks = 50**

A. Tick the right option. [6 × 1 = 6]

1. How many hours is the Indian Standard Time ahead of the Greenwich Mean Time?

   (a) 6½ hours ☐ (b) (b) 5½ hours ☐ (c) 4½ hours ☐

2. Which map has features such as rivers, mountains, deserts etc?

   (a) Political map ☐ (b) Sketch ☐ (c) Physical map ☐

3. The average weather condition of a place over a long period of time is called

   (a) climate ☐ (b) weather ☐ (c) atmosphere ☐

4. The capital city of the Democratic Republic of the Congo is -

   (a) Kinshasa ☐ (b) Matadi ☐ (c) Livingstone ☐

5. Greenland is the world's largest

   (a) peninsula ☐ (b) island ☐ (c) country ☐

6. Saudi Arabia earns a lot of money by exporting

   (a) dates ☐ (b) camels ☐ (c) petroleum ☐

B. Match the following. [7 × 1 = 7]

| | |
|---|---|
| 1. Downs | a. 0° meridian |
| 2. Camel | b. are religious cities |
| 3. Pampas | c. 66½° S |
| 4. Tropic of Capricorn | d. Ship of the Desert |
| 5. Mecca and Medina | e. 23½° S |
| 6. Antarctic Circle | f. Australia |
| 7. Greenwich | g. South America |

C. Fill in the blanks. [7 × 1 = 7]

1. In a globe, the lines running between the two poles are called_____.
2. High mountains are shown in maps in _____ colour.

3. The _____ of a place can vary from day to day.
4. The _____ zone is commonly known as the Polar Region.
5. _____ is the official language of DRC.
6. The Tropic of _____ passes through the centre of Saudi Arabia.
7. People of Greenland prefer themselves to be called _____.

D. Write T for true and F for false. [6 × 1 = 6]

1. A person who makes maps as a profession is called a meteorologist. ☐
2. India has the largest railway network in the world. ☐
3. Days are longer near the equator than far away from it. ☐
4. Pygmies settle down in villages and grow crops. ☐
5. Machinery reduces human labour on the ranches. ☐
6. Improving Public transport can reduce congestion on the roads. ☐

E. Answer the following questions. [6 × 4 = 24]

1. What is a grid? How can we use it to locate a place on the globe?
2. What do you mean by the scale of a map.
3. Why do places located near the sea have a moderate climate?
4. Where are most of the grasslands in the world found and why?
5. Which river runs through the Democratic Republic of the Congo?
6. What are icebergs?

# TEST PAPER - Class 5

## GENERAL KNOWLEDGE

**Total Marks = 50**

A. Give one word answer for the following [5 × 3 = 15]

1. What is 100 divided by 8? _____
2. Which instrument is used to find directions? _____
3. Which country's flag has 50 stars? _____
4. What is the mongoose famed for killing? _____
5. What are biceps, triceps, and hamstring examples of? _____

B. What are the following called? [5 × 3 = 15]

1. Study of plants _____
2. A river or stream flowing into a large river _____
3. Instrument used to find direction _____
4. A portion of sea partly enclosed by land _____
5. The place where the pilot sits _____

C. Match the following. [10 × 2 = 20]

| | | | |
|---|---|---|---|
| 1. | Study of Living things | (e) | Thames |
| 2. | Study of heavenly bodies | (g) | Periscope |
| 3. | Submarine | (i) | Biology |
| 4. | An egghead | (b) | Astronomy |
| 5. | Mecca | (f) | Mint |
| 6. | Tipu Sultan | (c) | Saudi Arabia |
| 7. | As nutty as fruitcake | (h) | Mauryan Dynasty |
| 8. | Coins are made here | (d) | Very foolish or silly |
| 9. | Ashoka | (a) | Tiger of Mysore |
| 10. | London | (j) | A very intelligent person |